Quiz 1. Wednesday Afternoon

Name:

1) Draw bicyclo[2.2.2]octane using line angle notation. (3 pts)

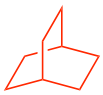

or

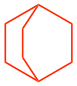

2)

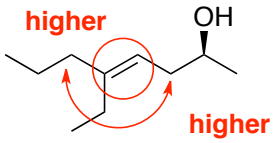

Identify and assign using E/Z and/or R/S all stereocenters on the following molecule. (3 pts)

"epposite!"

E

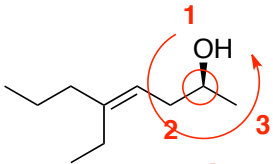

S

3)

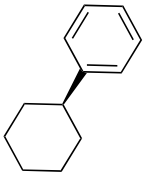

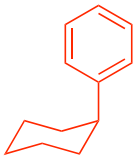

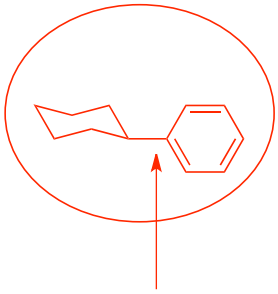

Draw both chair conformations of the following molecule and circle the one that is lower in energy. (4 points)

equitorial = lower in energy